Name: _____ Date: _____

Phases of the Moon

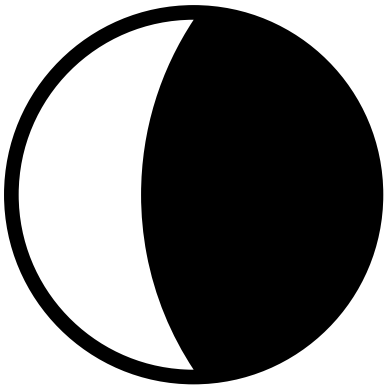

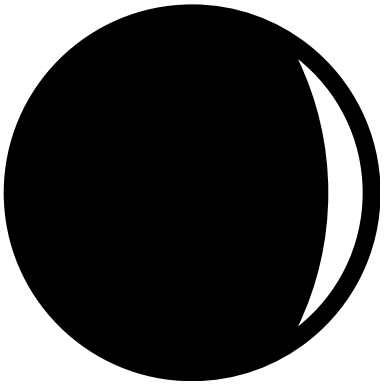

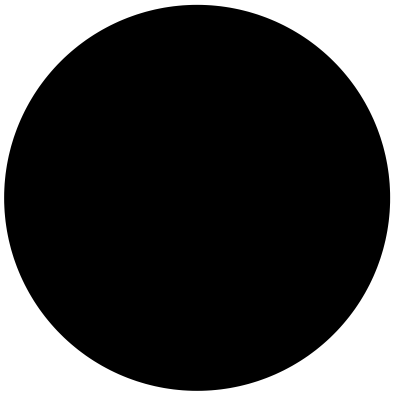

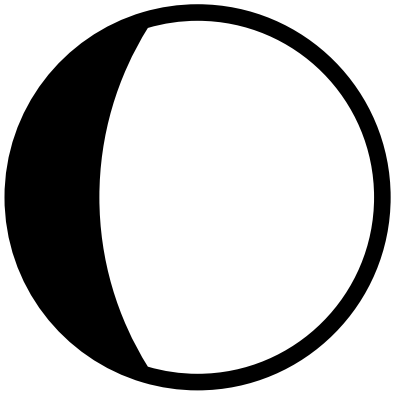

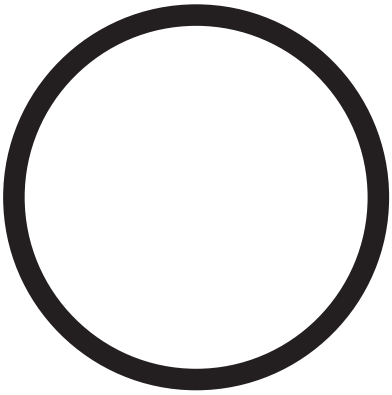

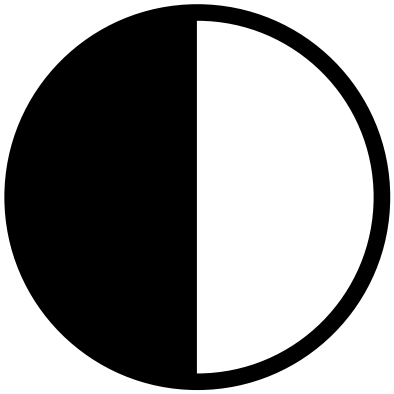

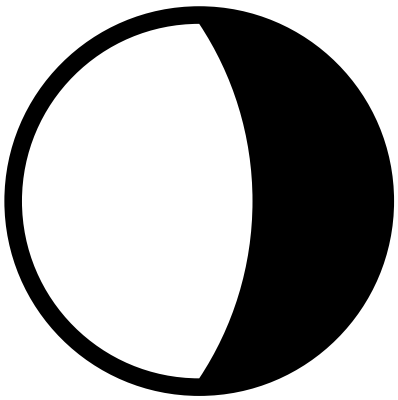

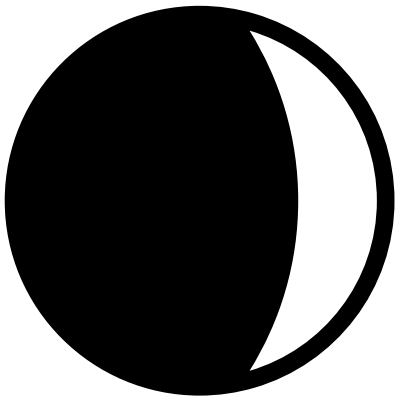

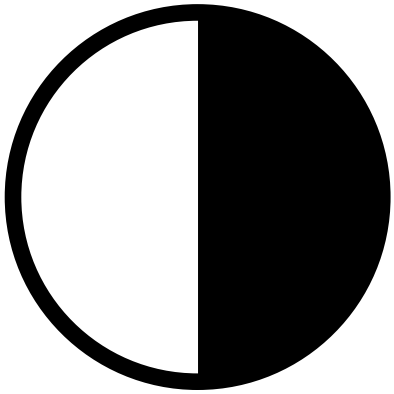

Write which phase of the moon is shown.

Name: **Answer Key** Date: _____

Phases of the Moon

Write which phase of the moon is shown.

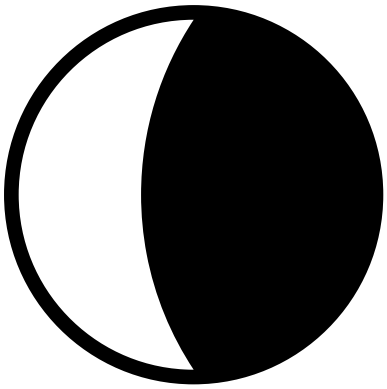

waning crescent

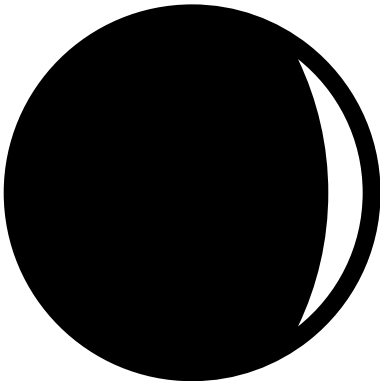

waxing crescent

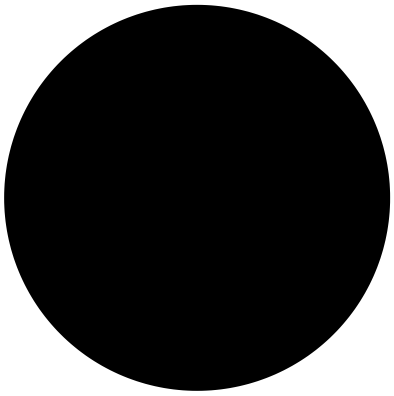

new moon

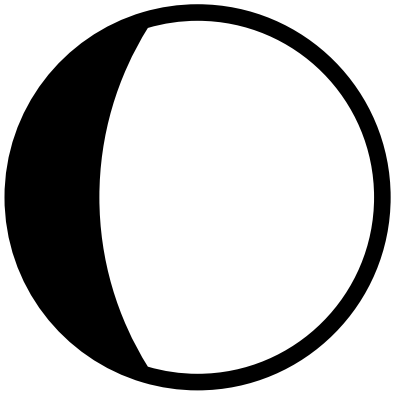

waxing gibbous

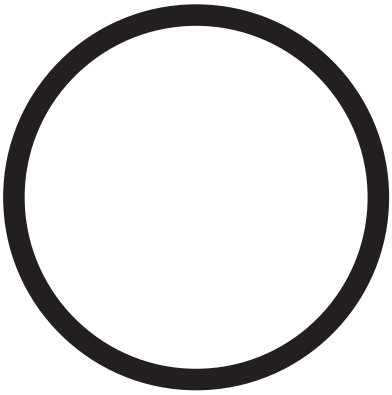

full moon

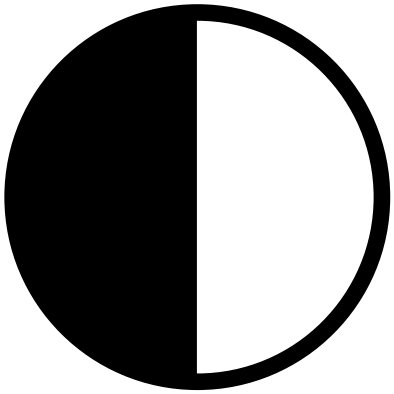

first quarter

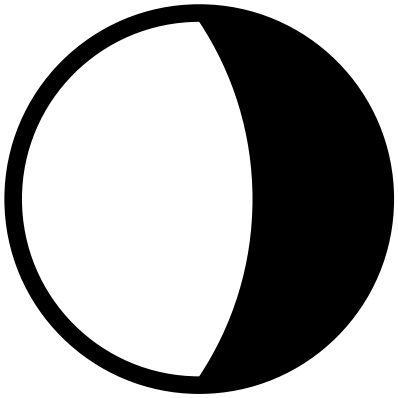

waning gibbous

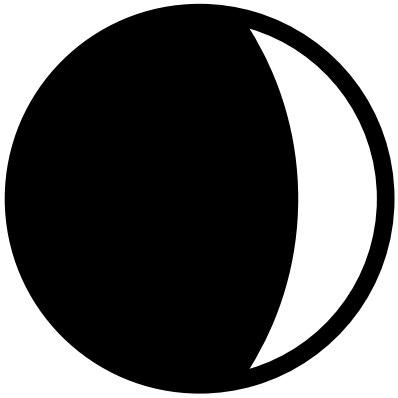

waxing crescent

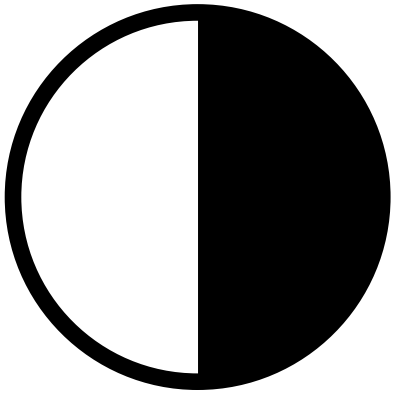

last quarter

Name: _____ Date: _____

Phases of the Moon

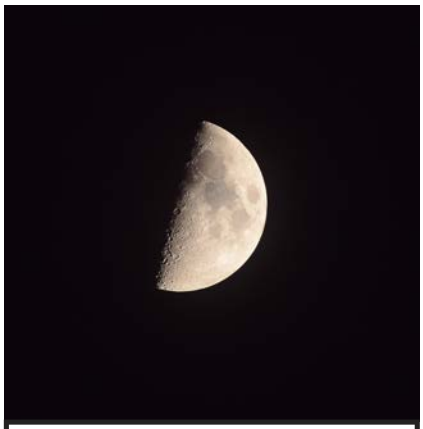

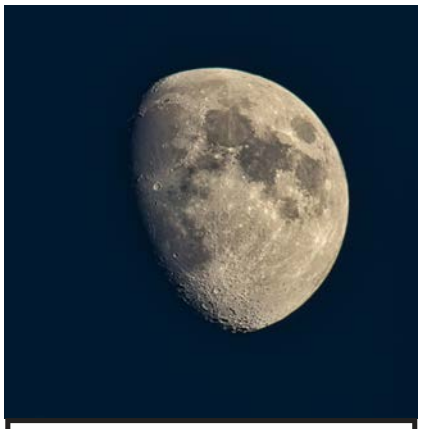

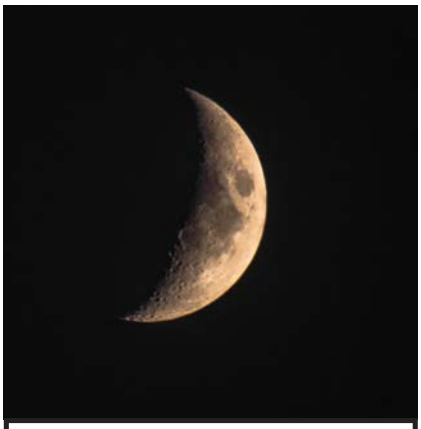

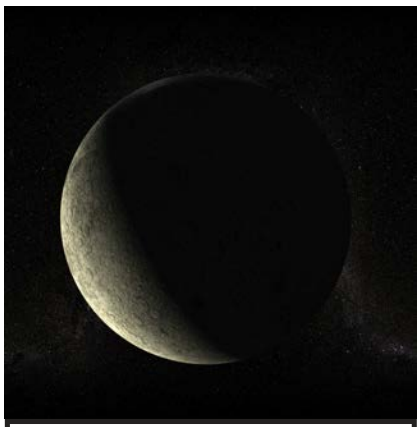

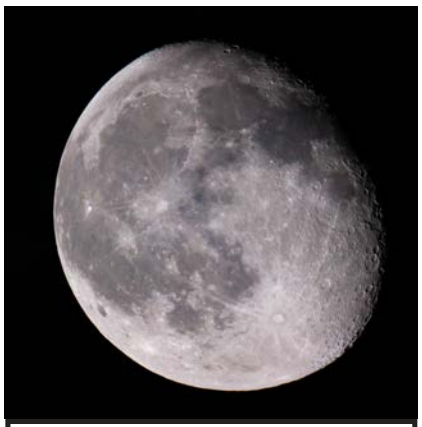

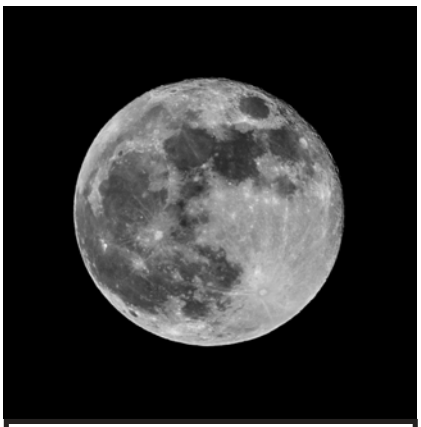

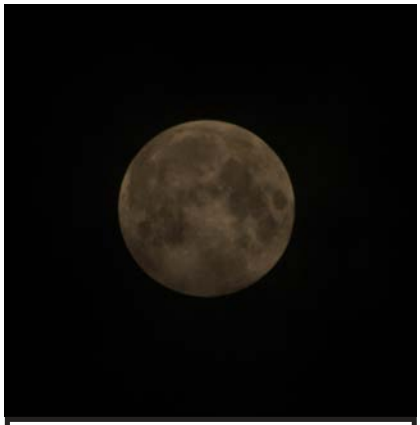

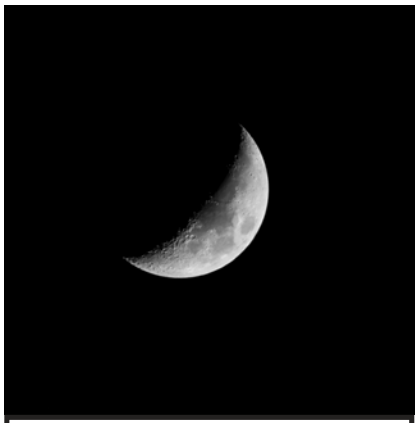

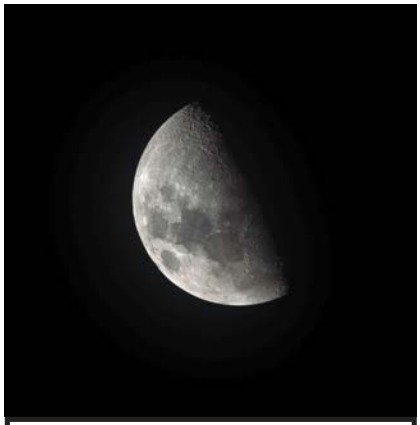

Write which phase of the moon is shown.

Answer Key

Name: _____ Date: _____

Phases of the Moon

Write which phase of the moon is shown.

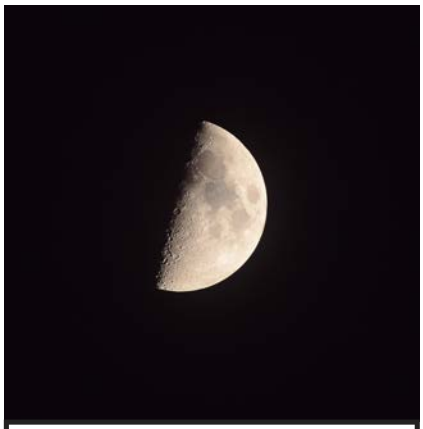

first quarter

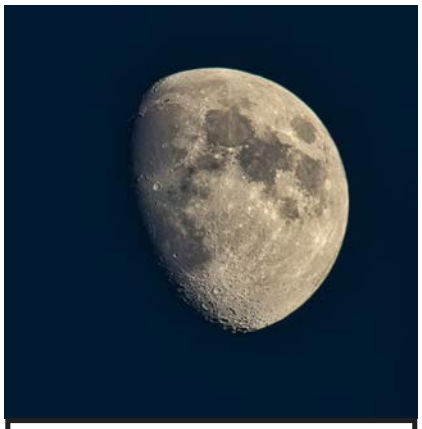

waxing gibbous

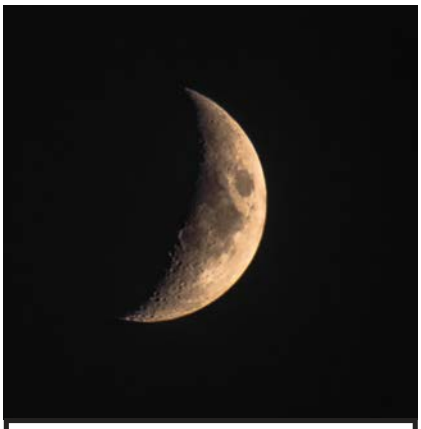

waxing crescent

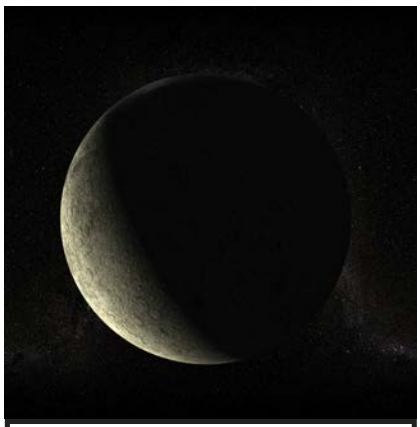

waning crescent

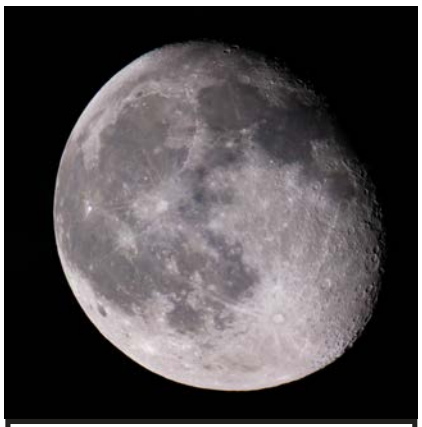

waning gibbous

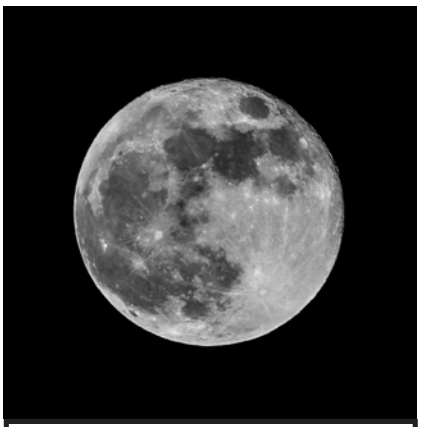

full moon

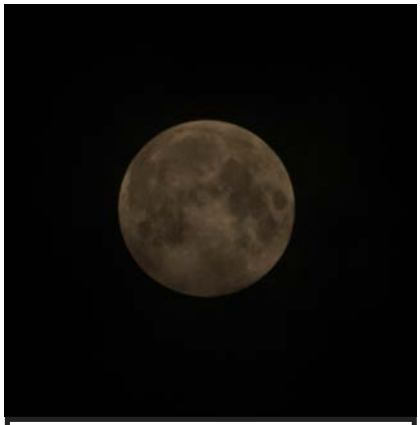

new moon

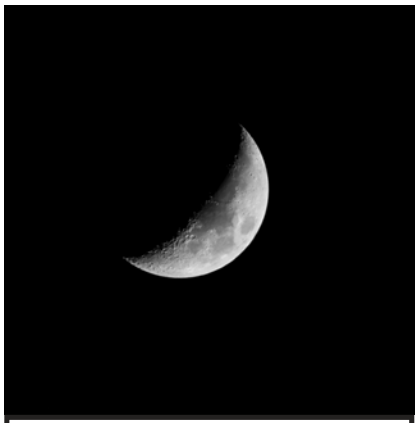

waxing crescent

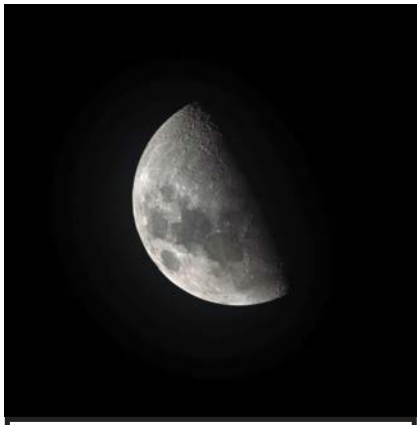

last quarter